SuperNova PRESCHOOL

LEARN TO BE DISTINCT

Admission Test 2017

Maths

Name: _____ **Class:**Prep

Time Allowed:45 Minutes **Total Marks:**25

Q. 1

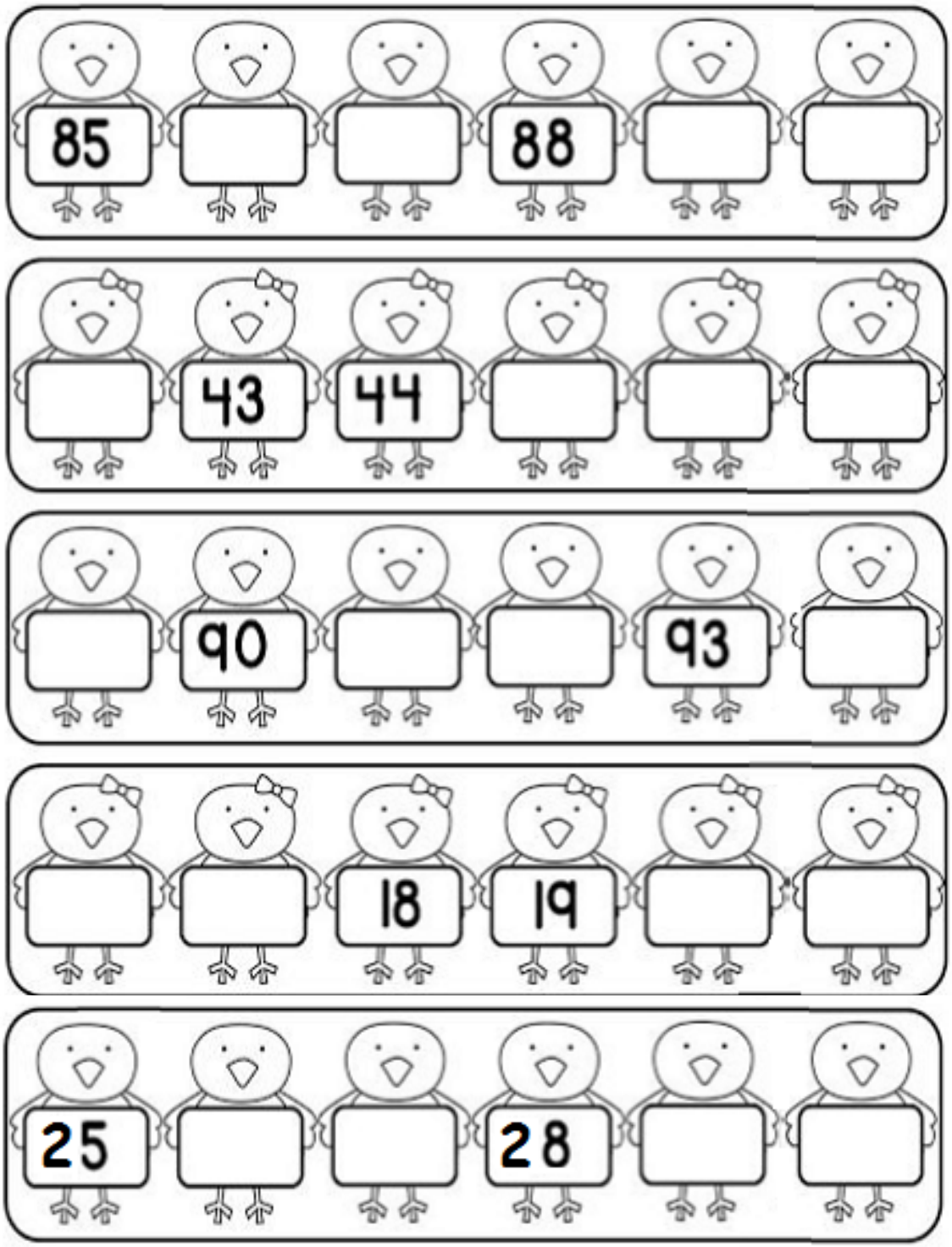

Fill in the missing numbers /10

Q. 2

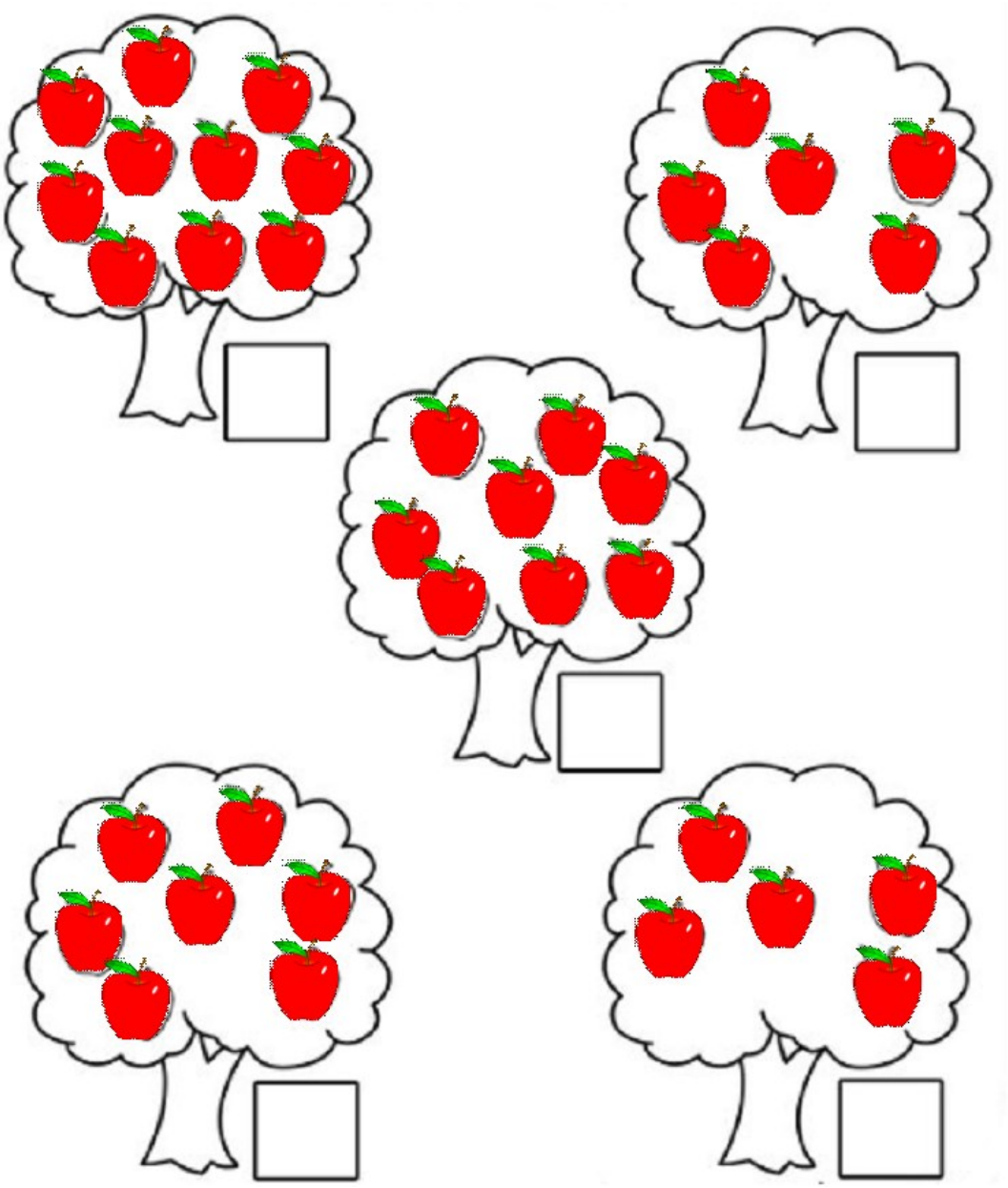

Count the apples and write the numbers in the box. /2.5

Q. 3 Write the number spellings /5

1	
3	
5	
7	
9	

Q. 4

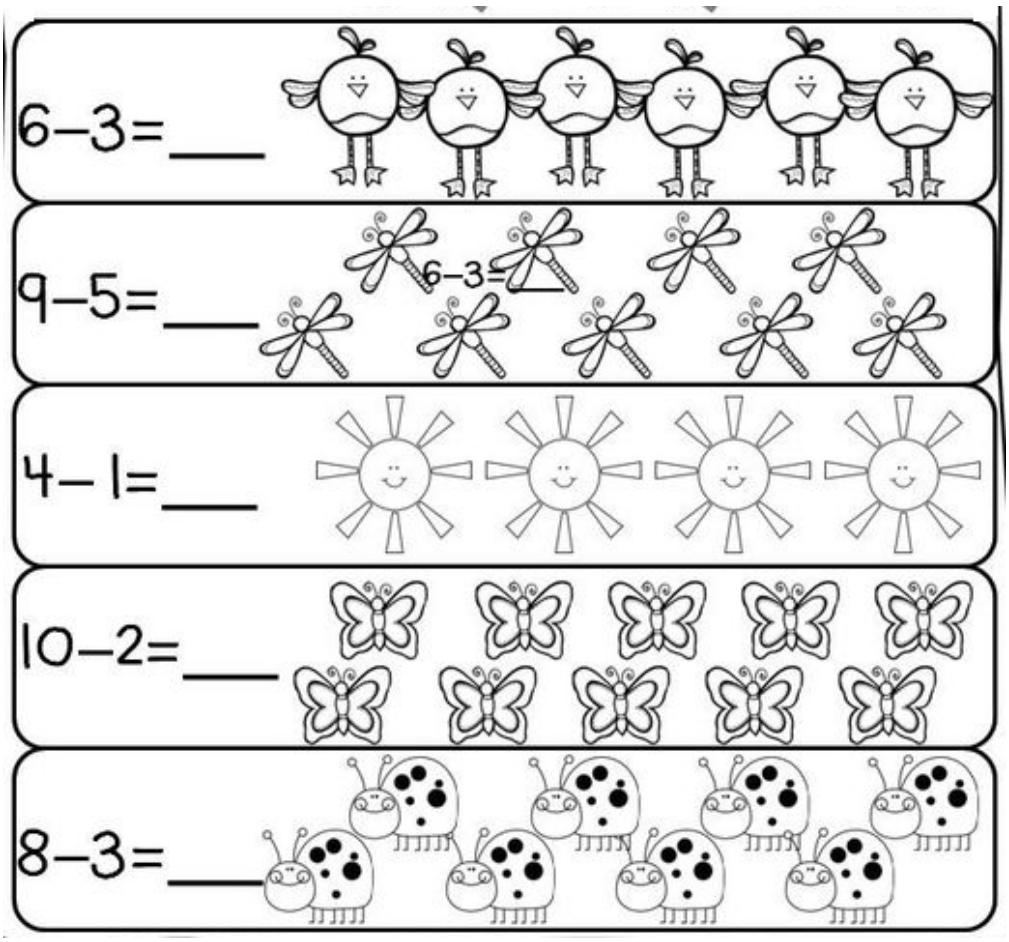

Simple Subtraction. /2.5

Q. 5

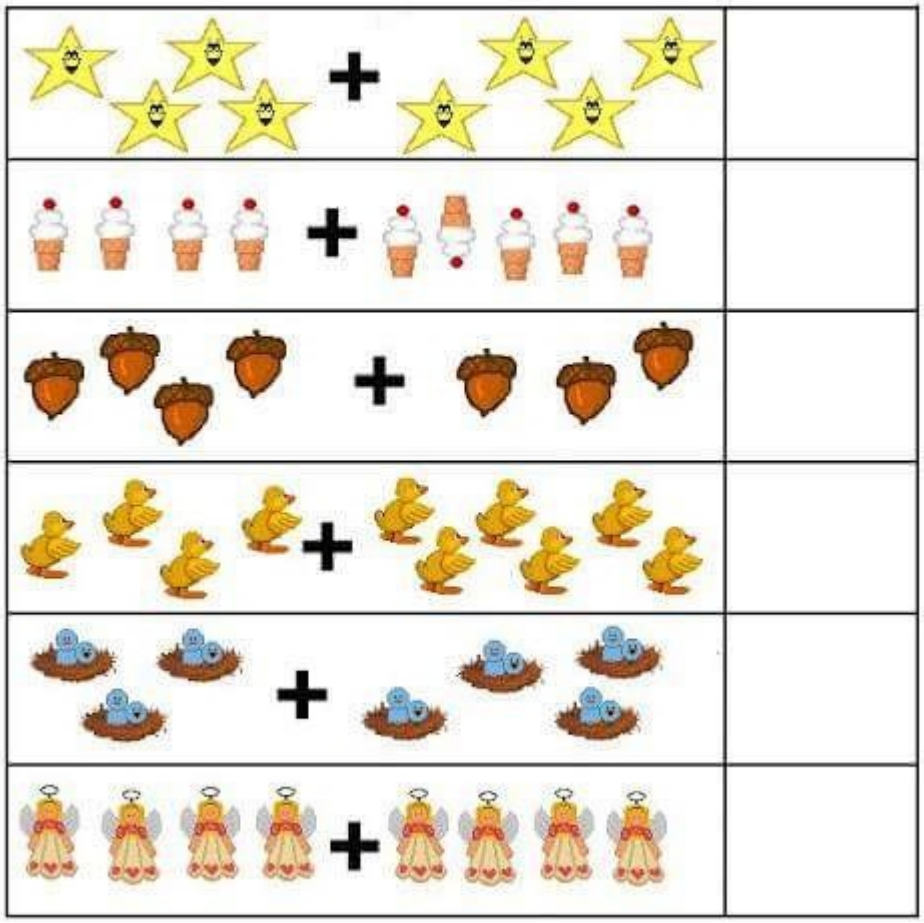

Simple addition /3

Q. 4

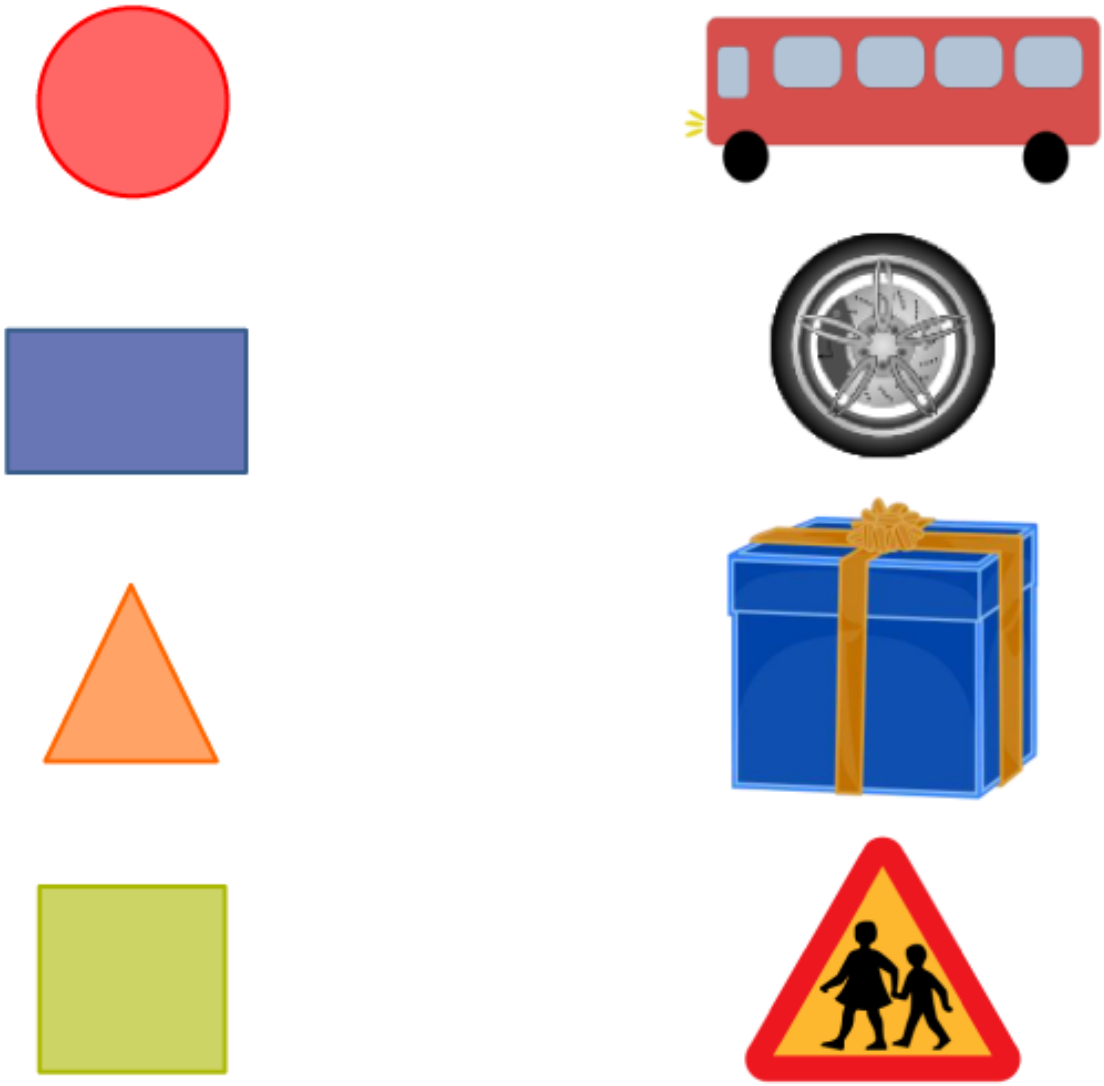

Match the shape with the object. /2